Soalan 1 hingga 10 (10 markah)

Lengkapkan jadual di bawah

Lambang	Nama not	Nilai not
𝅝	(1)	(2) .....
𝅗𝅥.	(3)	(4) .....
𝅗𝅥	(5)	(6) .....
♩	(7)	(8) .....
♪	(9).....	(10) .....
𝅘𝅥𝅯	Semikuaver	1/4

Soalan 11 hingga 30 (20 markah)

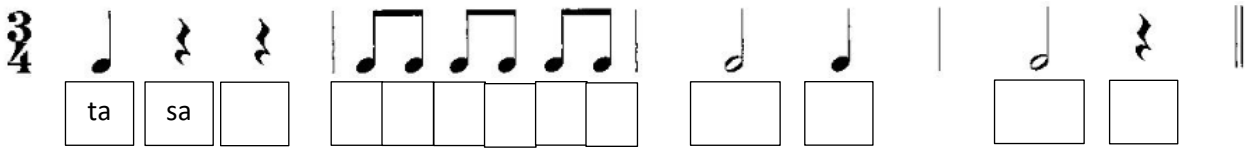

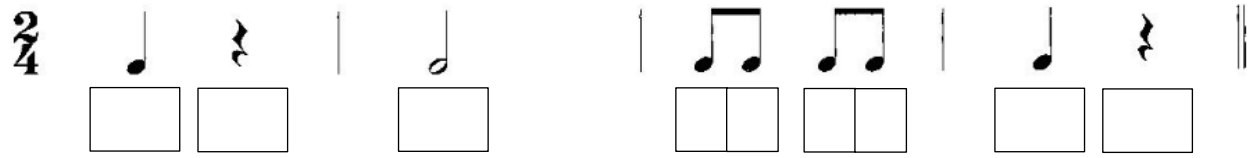

Tuliskan sebutan irama pada petak kosong

Soalan 31 hingga 40 (10 markah)

Tulis jumlah nilai not.

41	𝅝 + 𝅗𝅥. + 𝅗𝅥 =		46	𝅗𝅥. + 𝅗𝅥 + ♩ =	
42	𝅝 + 𝅗𝅥 + ♩ =		47	♩ + ♩ + ♩ =	
43	♩ + 𝅗𝅥. + ♩ =		48	♪ + ♪ + 𝅗𝅥 =	
44	♩ + ♪ + ♪ =		49	𝅗𝅥 + 𝅗𝅥 + 𝅗𝅥 =	
45	𝅝 + ♪ + ♪ =		50	𝅗𝅥. + 𝅗𝅥 + 𝅗𝅥 =	

Soalan 51 hingga 60 (10 markah)

Tuliskan isyarat tangan Curwen

51 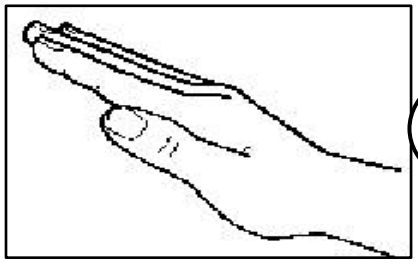

52 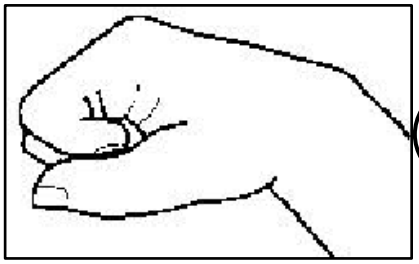

53 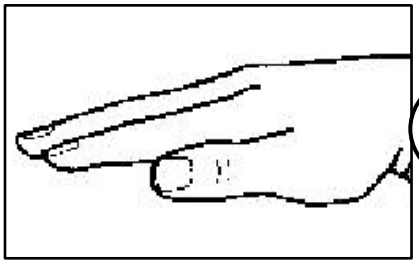

54 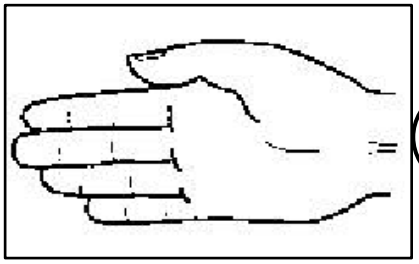

55 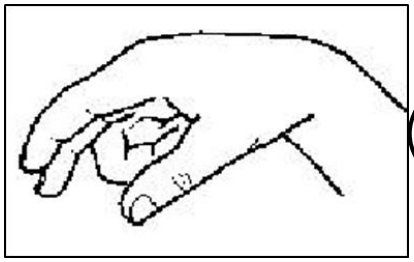

56 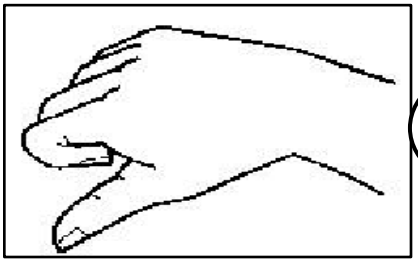

57 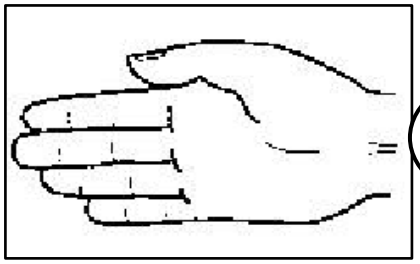

58 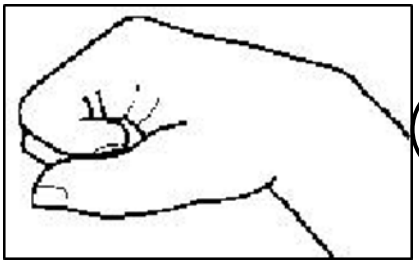

59 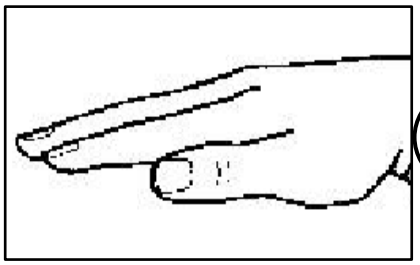

60 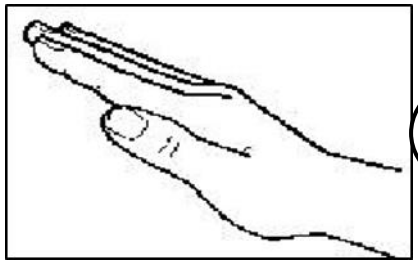

Soalan 61 hingga 70 (20 markah)

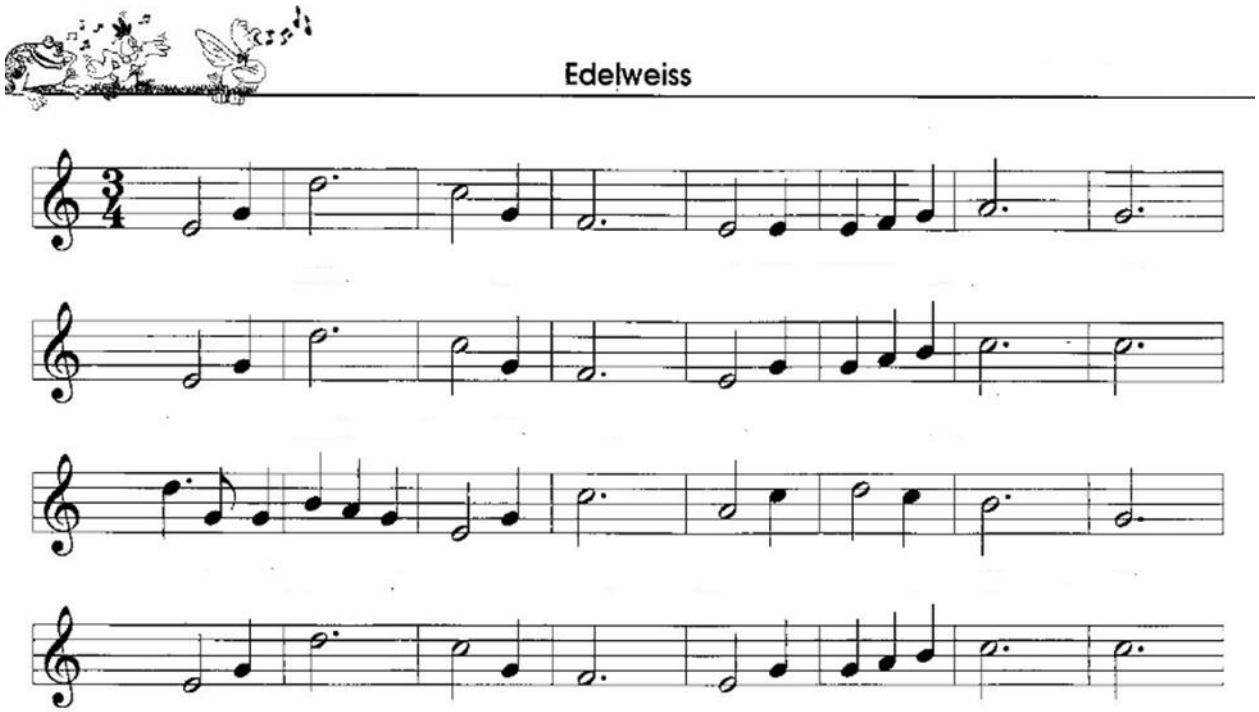

Jawab soalan berdasarkan skor lagu di bawah.

61. Apakah tajuk lagu di atas? ……

62. Apakah meter lagu di atas? ……

63. Berapakah jumlah not kuaver? ……

64. Berapakah jumlah not krocet? ……

65. Berapakah jumlah not minim? ……

66. Berapakah jumlah not minim bertitik? ……

67. Apakah nama not yang paling kerap digunakan dalam skor lagu di atas?.....

68. Bulatkan satu sahaja kedudukan not pada baluk yang paling tinggi.

69. Bulatkan satu sahaja kedudukan not pada baluk yang paling rendah.

70. Bulatkan garisan penamat lagu di atas.

KERTAS SOALAN TAMAT